Corbett maths

2D Shapes

Video 1 on www.corbettmaths.com

Examples

Click here

Scan here

Workout

Question 1: Draw the following shapes

(a) A square (b) A rectangle (c) A circle (d) A triangle

(e) A semi-circle (f) A pentagon (g) An octagon (h) A hexagon

(i) A decagon (j) A heptagon

Question 2: Name each of the shapes below

(a)

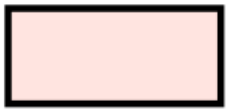

(b)

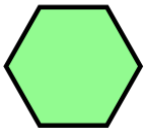

(c)

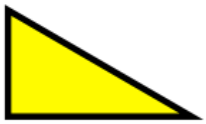

(d)

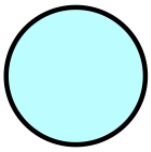

(e)

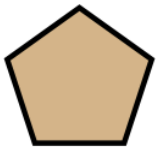

(f)

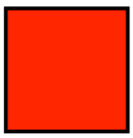

(g)

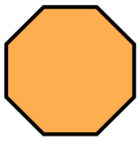

(h)

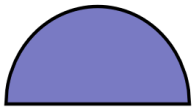

Question 3: Name each of the polygons below

(a)

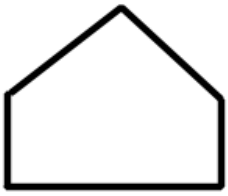

(b)

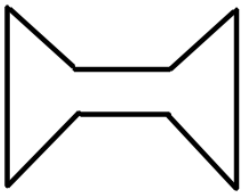

(c)

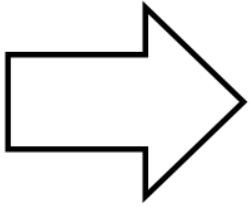

© CORBETTMATHS 2016

2D Shapes

Video 1 on www.corbettmaths.com

Apply

Question 1: Draw 4 different hexagons.

Question 2:

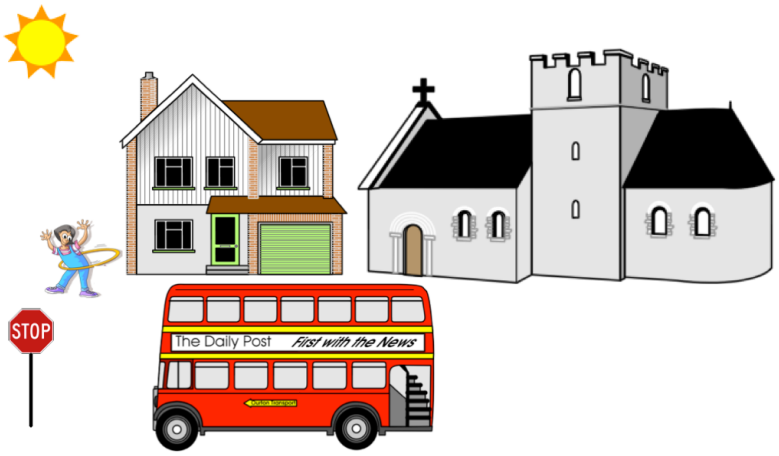

Below is a picture of a street.
Write down any 2D shapes you see and what they are in the picture.

Question 3:

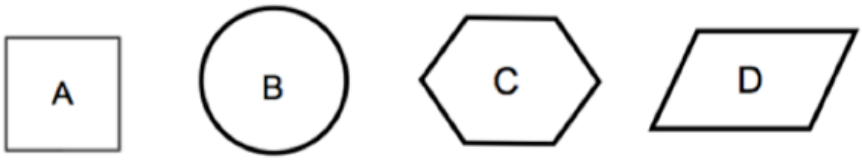

Can you spot any mistakes below?

(a) Name shape A — Square (1)

(b) Name shape B — Circle (1)

(c) Name shape C — Pentagon (1)

(d) Name shape D — Diamond (1)

Answers

Click here

Scan here

© CORBETTMATHS 2016